1. Which map symbol is an uncrossable lake?	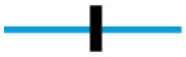
	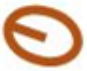
	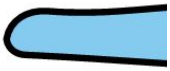
	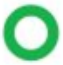

2. What colour is open forest on the map?	• White
	• Green
	• Blue
	• Brown

3. How is a control shown on the map?	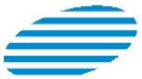
	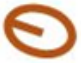
	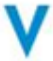
	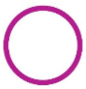

4. Which symbol represents a hedge?	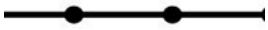
	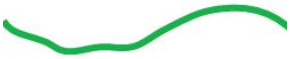
	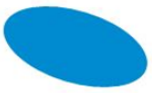
	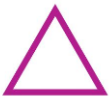

5. What does this show?	• A stream
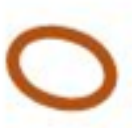	• A hedge
	• A depression
	• A hill

6. What colour is open land on the map?	• Blue
	• Green
	• Yellow
	• Brown

7. Which map symbol represents a wet ditch?	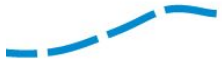
	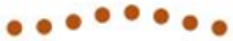
	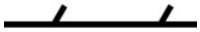

8. Where are you not allowed to run?	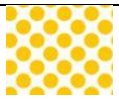
	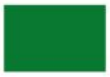
	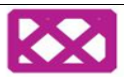
	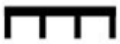